Fossil Quiz

- Put your name on your paper
- Number your paper 1-6
- Leave room at the bottom for a picture and paragraph

Teacher note: this version does not give a list of the types of fossils for students to choose from, skip to slide 8 for word bank quiz version.

South Carolina Aquarium

1.

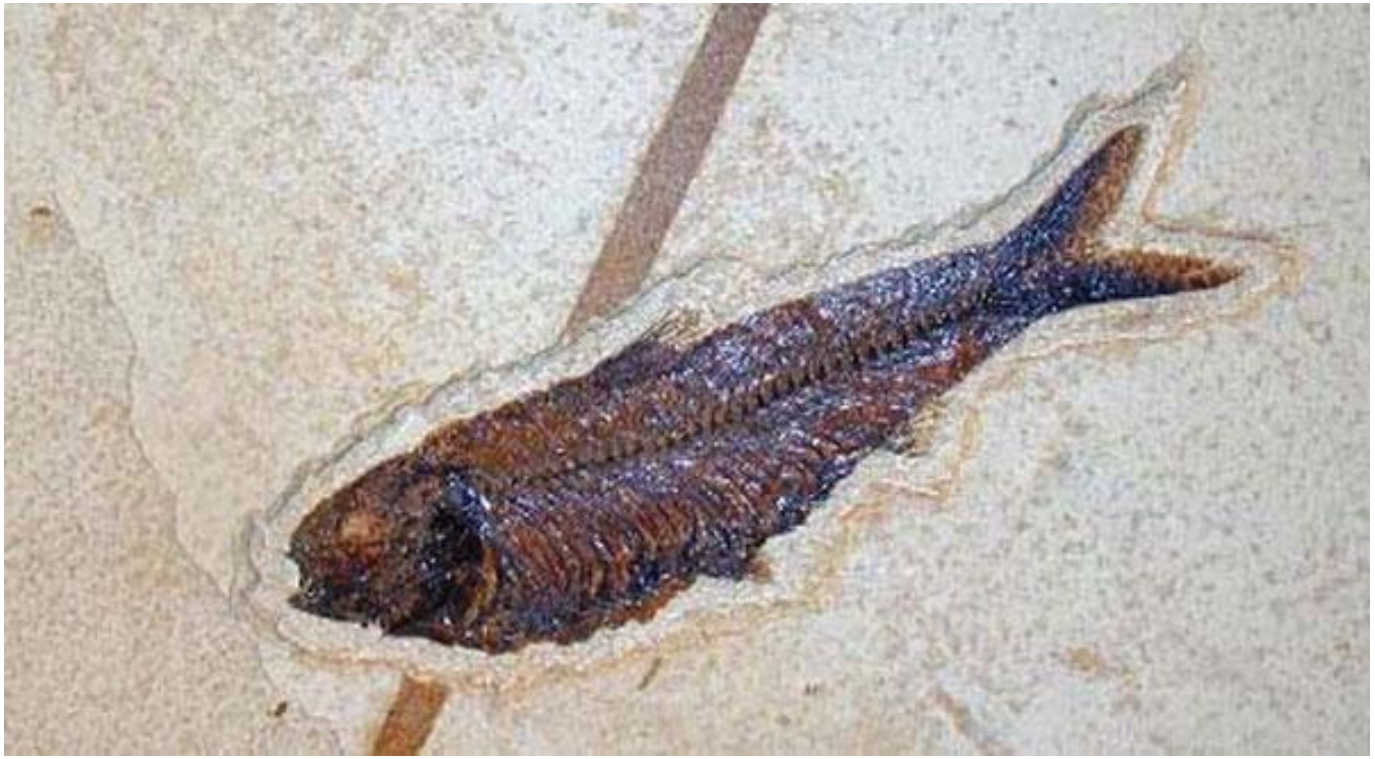

What type of fossil is this?

South Carolina Aquarium

2.

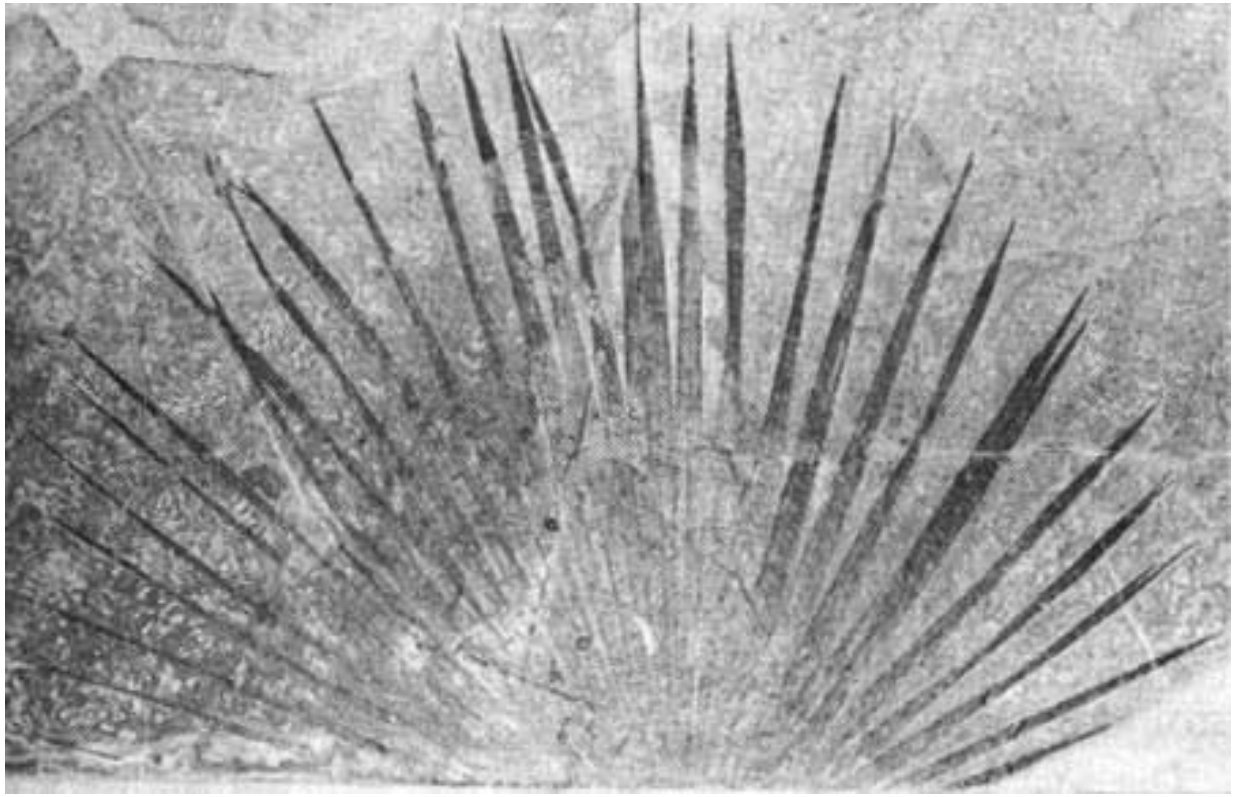

What type of fossil is this?

South Carolina Aquarium

3.

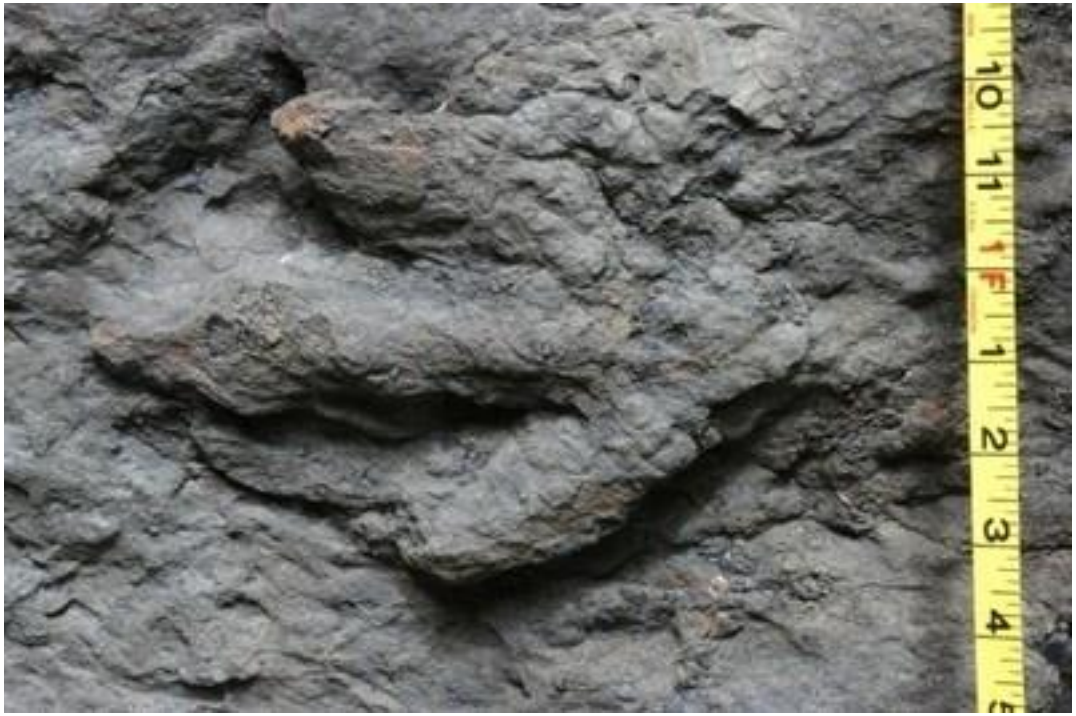

What type of fossil is this?

South Carolina Aquarium

4.

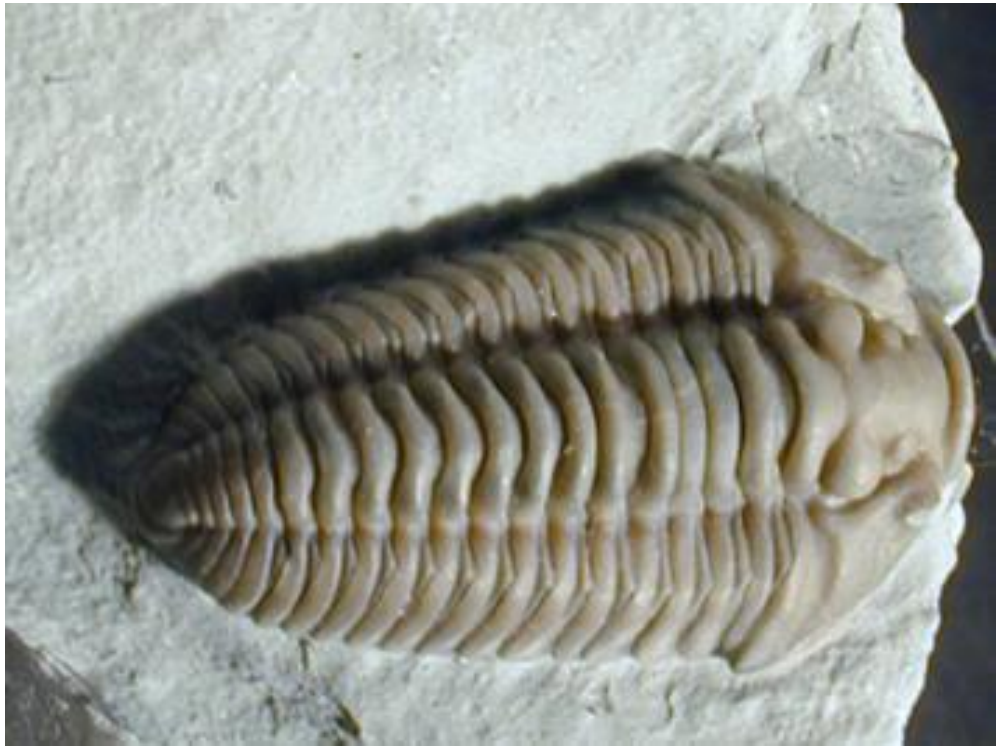

What type of fossil is this?

South Carolina Aquarium

5.

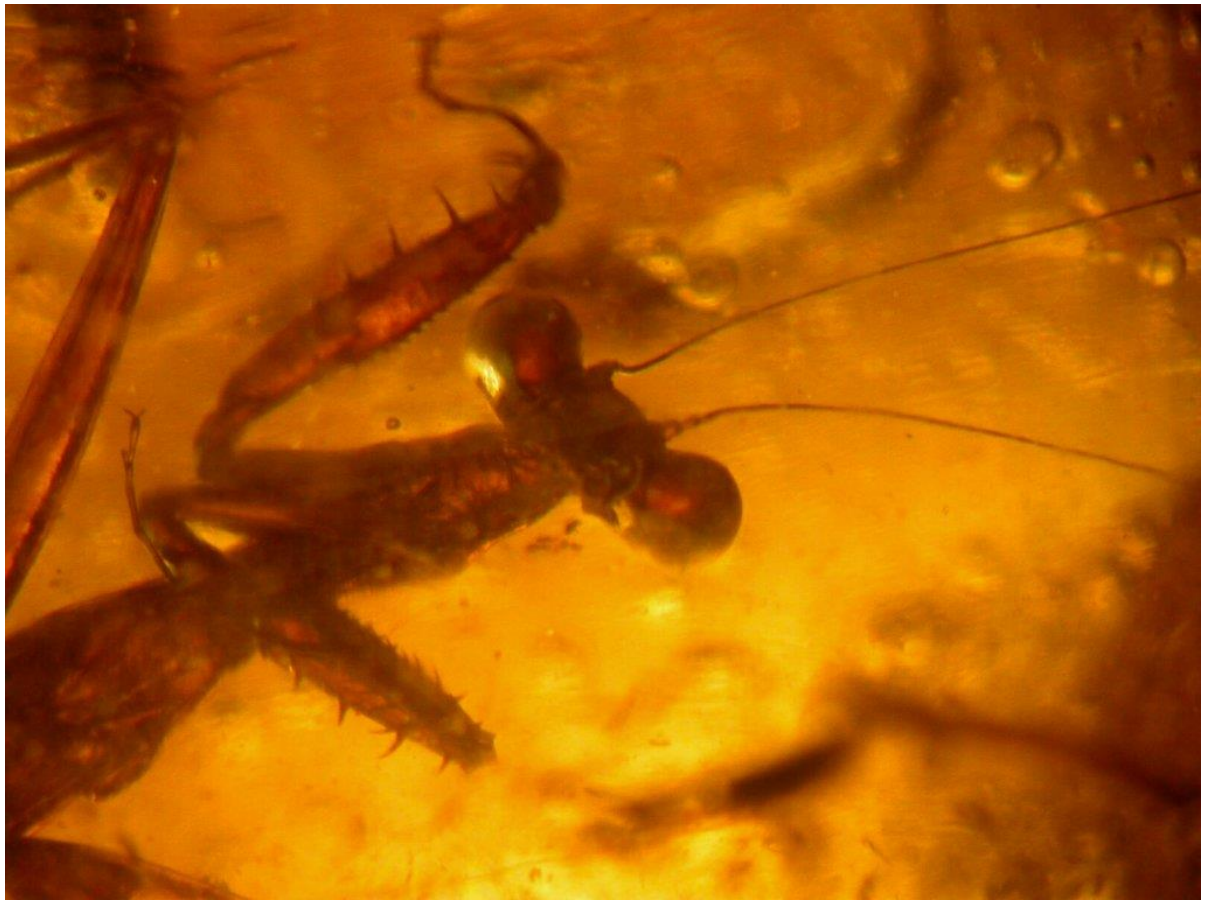

What type of fossil is this?

South Carolina Aquarium

6.

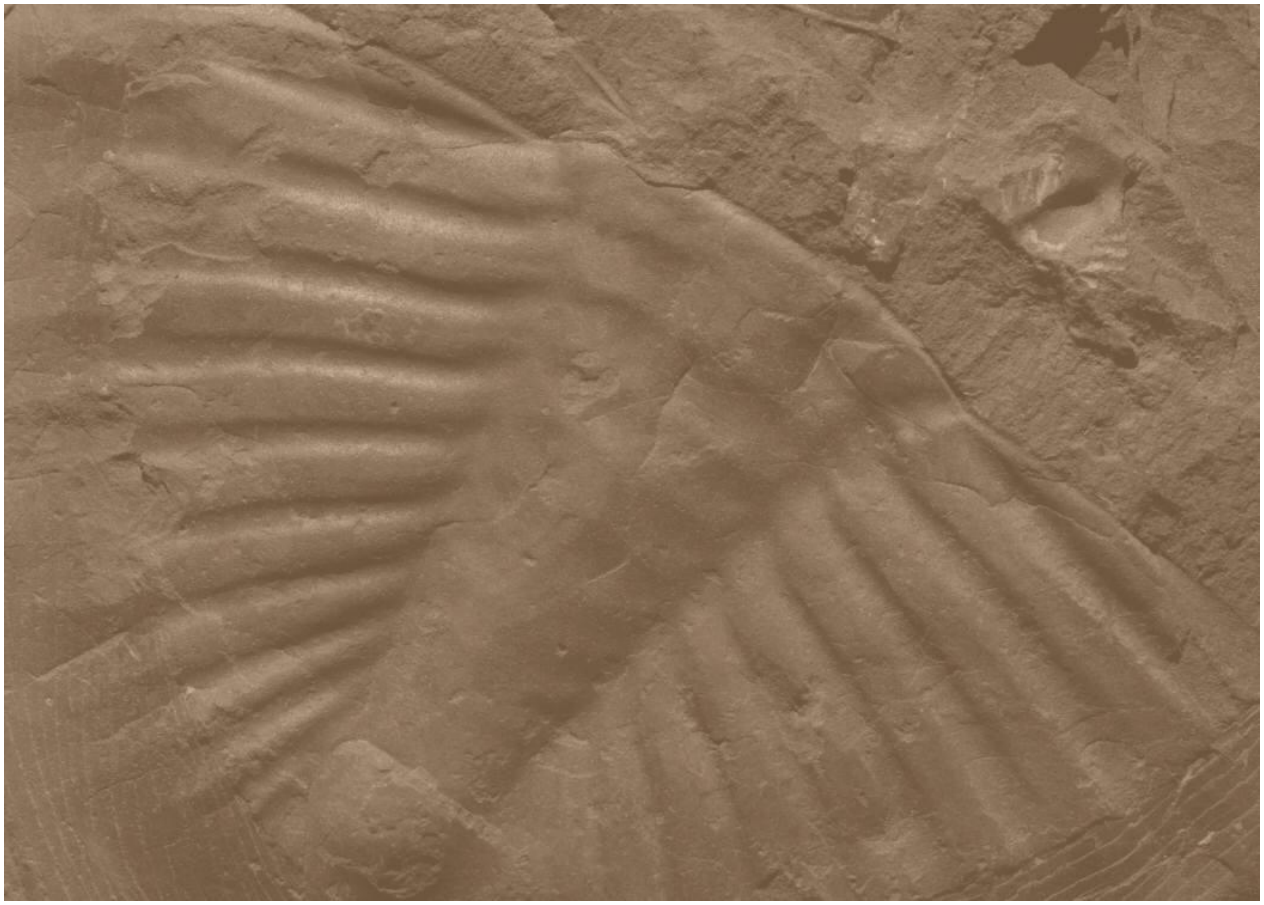

What type of fossil is this?

South Carolina Aquarium

Fossil Quiz

- Put your name on your paper
- Number your paper 1-6
- Leave room at the bottom for a picture and paragraph

Teacher note: this version <u>does</u> give a list of the types of fossils for students to choose from (word bank)

South Carolina Aquarium

1.

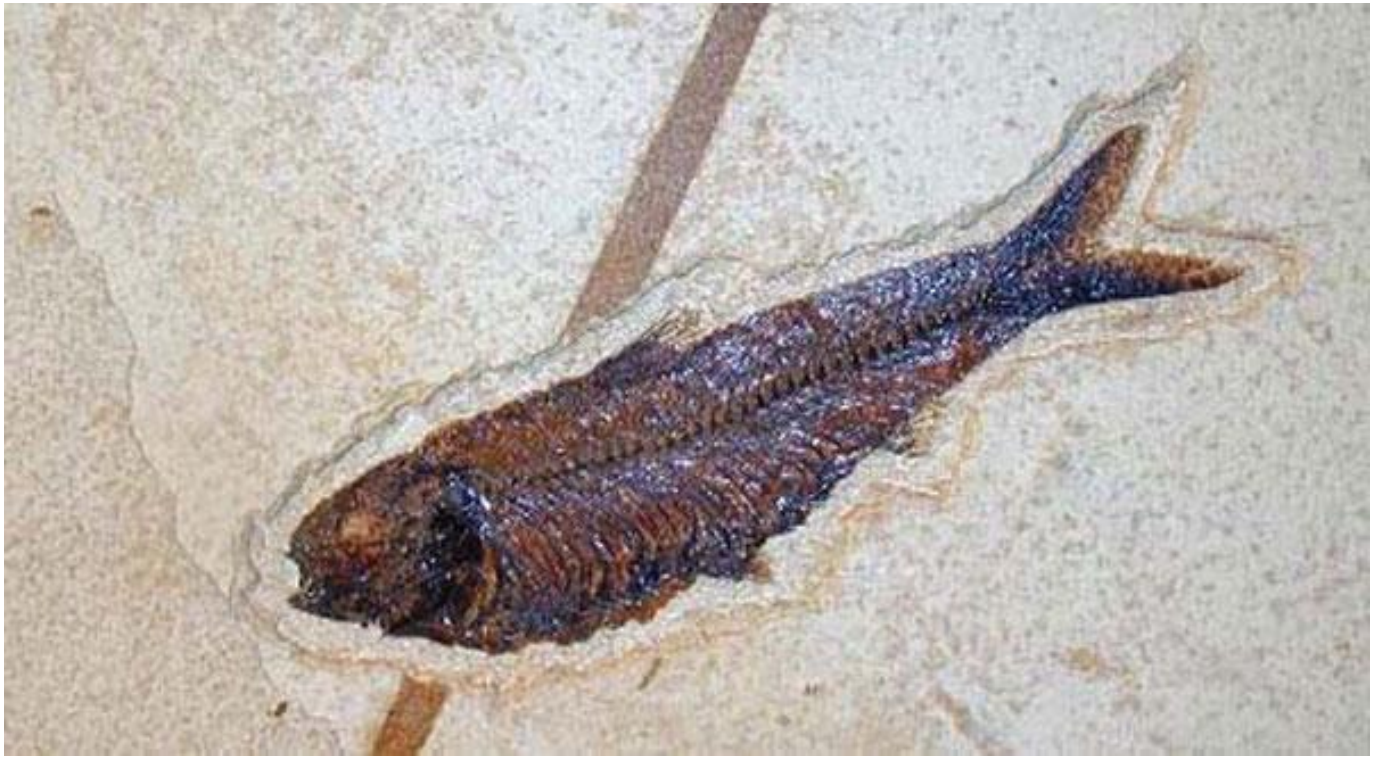

What type of fossil is this?

Fossil types: trace, carbon film, mold, petrified, cast, preserved remains

South Carolina Aquarium

2.

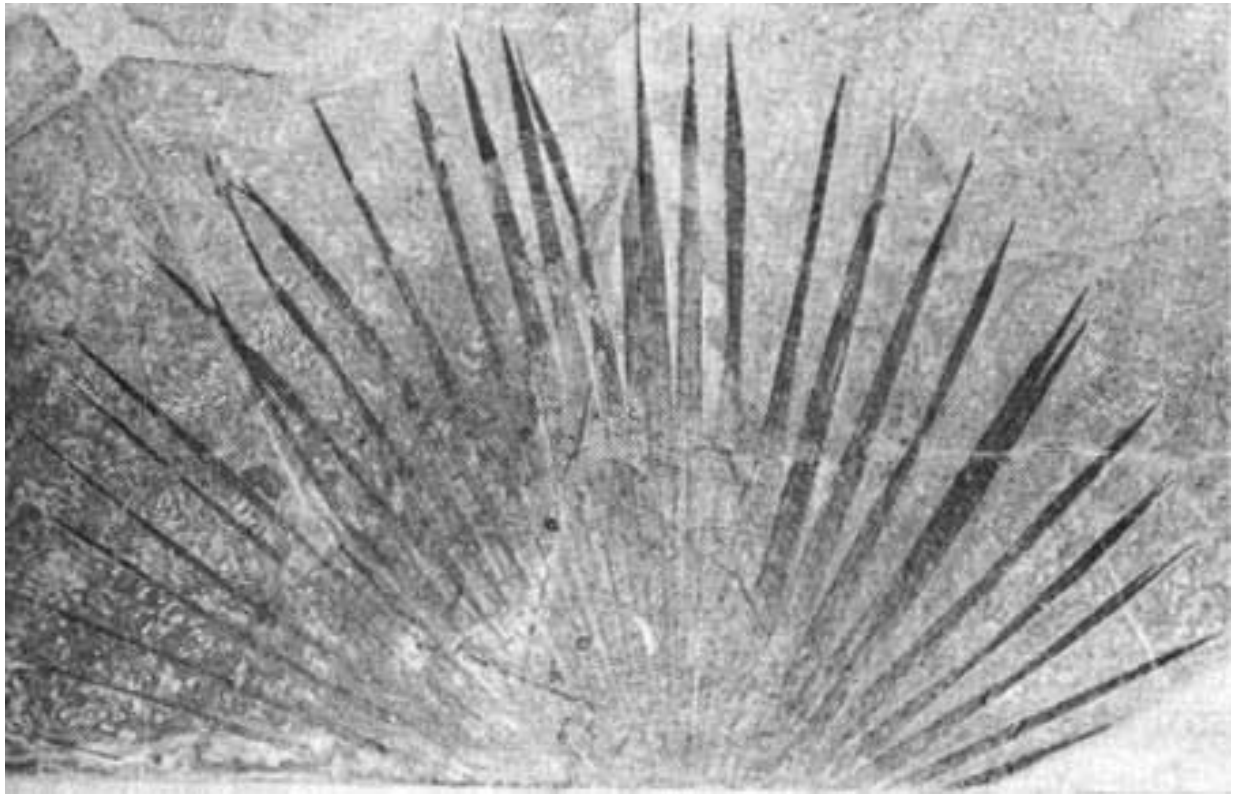

What type of fossil is this?

Fossil types: trace, carbon film, mold, petrified, cast, preserved remains

South Carolina Aquarium

3.

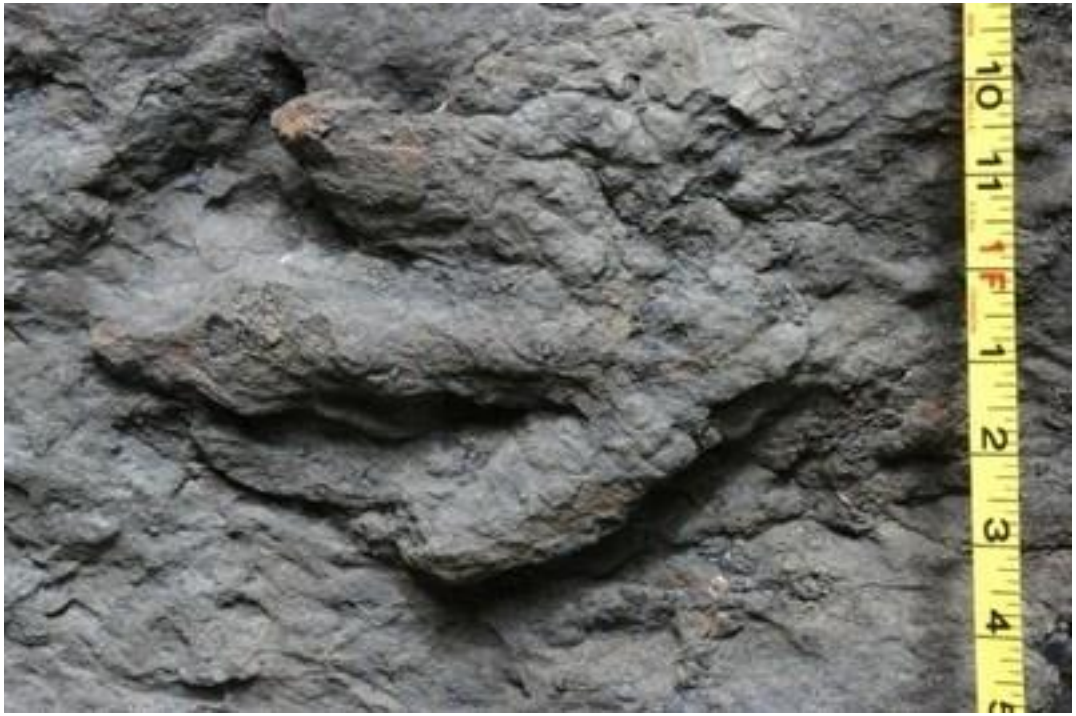

What type of fossil is this?

Fossil types: trace, carbon film, mold, petrified, cast, preserved remains

South Carolina Aquarium

4.

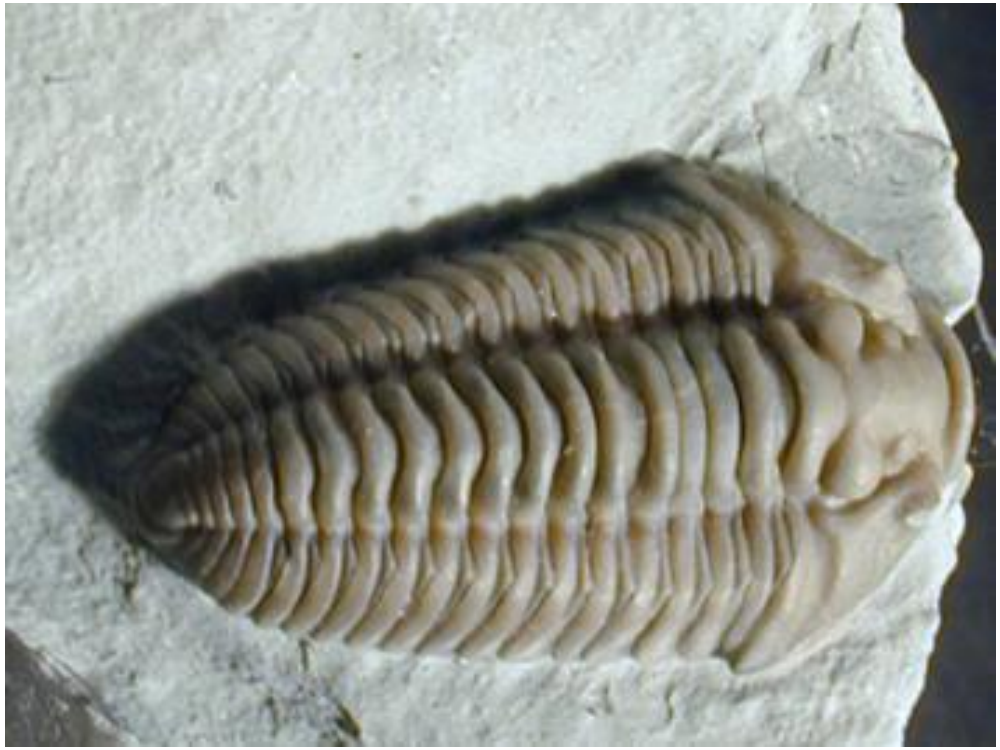

What type of fossil is this?

Fossil types: trace, carbon film, mold, petrified, cast, preserved remains

South Carolina Aquarium

5.

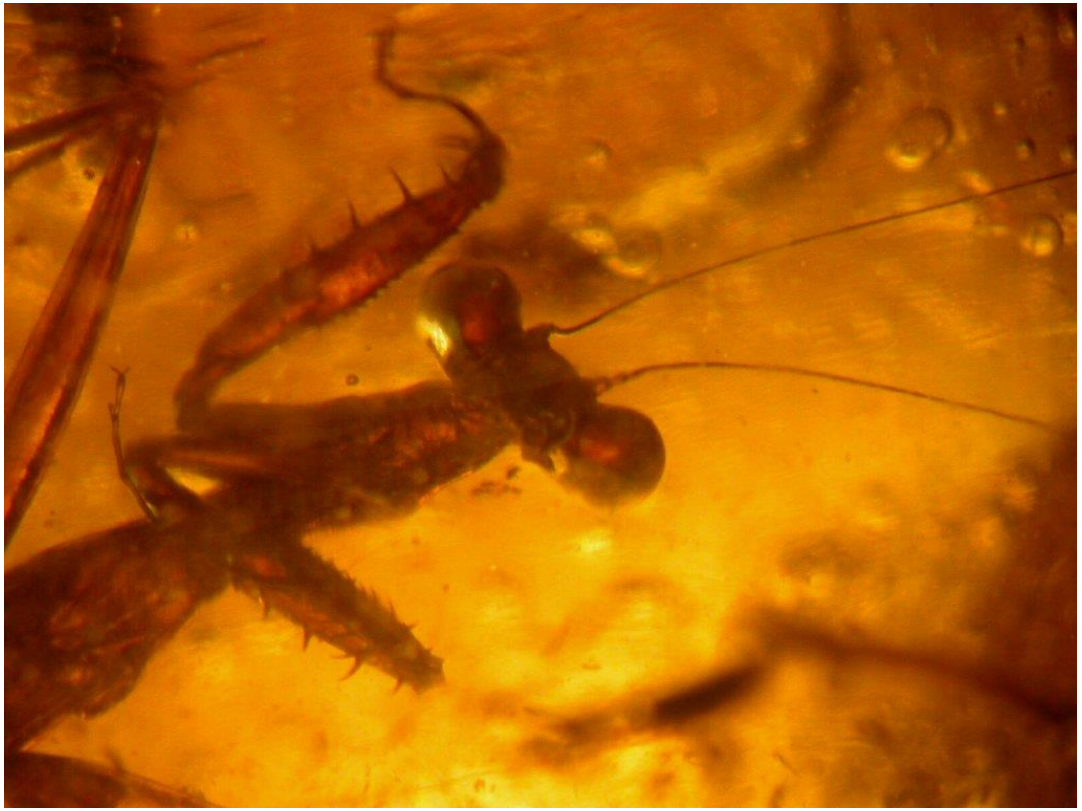

What type of fossil is this?

Fossil types: trace, carbon film, mold, petrified, cast, preserved remains

South Carolina Aquarium

6.

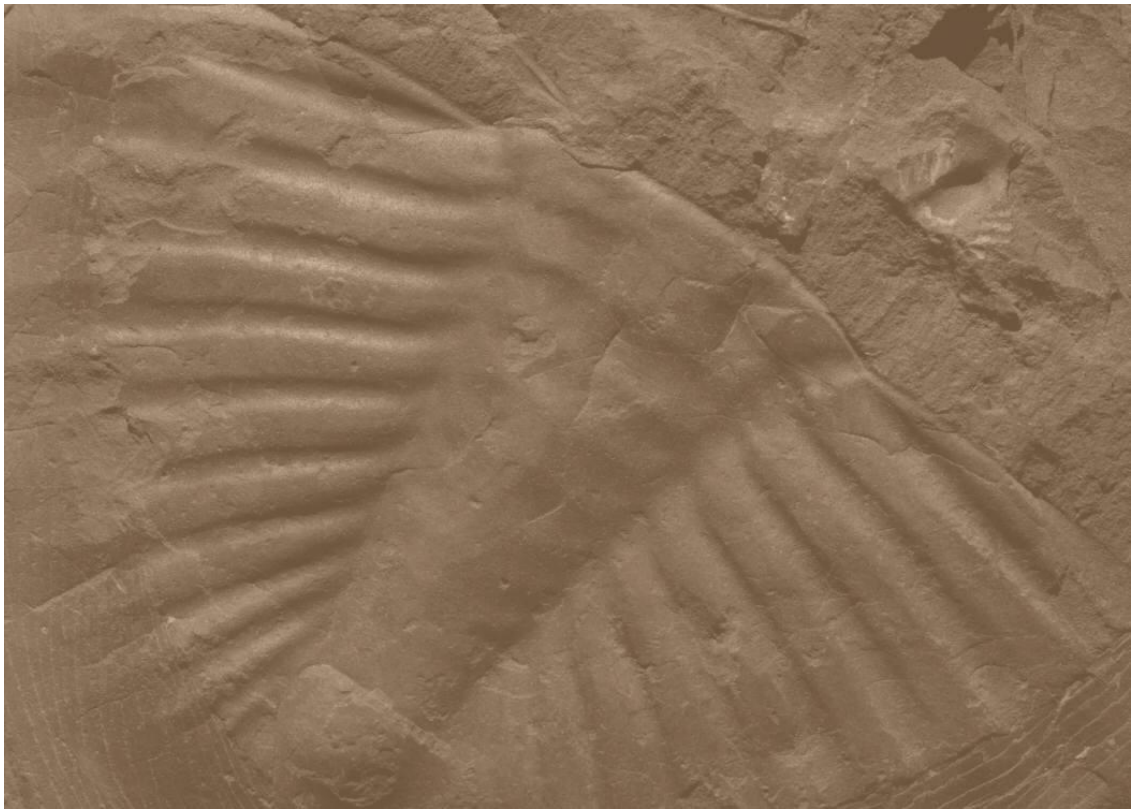

What type of fossil is this?

Fossil types: trace, carbon film, mold, petrified, cast, preserved remains

South Carolina Aquarium

Look at the following fossils. Draw what the missing fossil could look like.

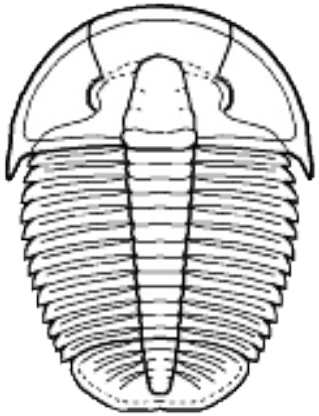

Triassic period

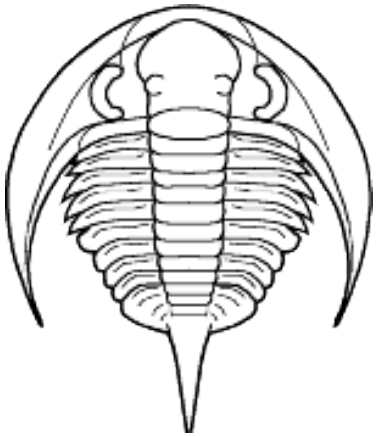

Jurassic period

Cretaceous period

South Carolina Aquarium

What reason can you give for why the fossil you drew was missing from the fossil record? Explain.